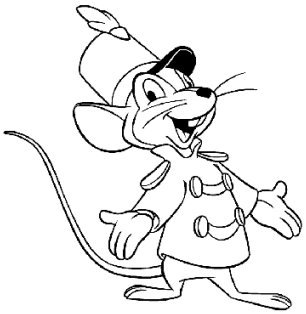

Colour the squares to match the totals.

N7

counting to 20

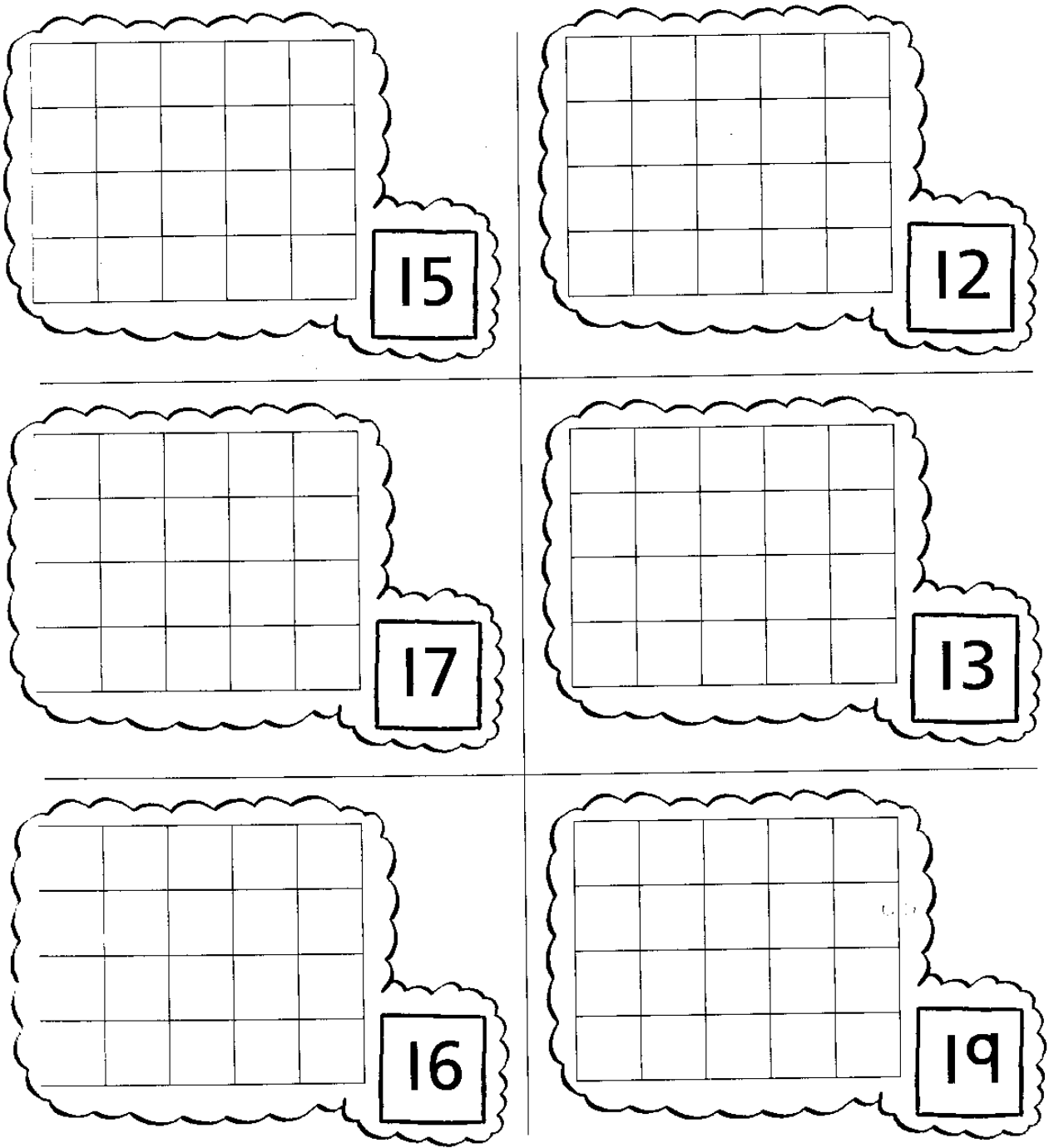

numbers from 1 to 20 on the last grid, and colour the multiples of two.

N8

counting in twos

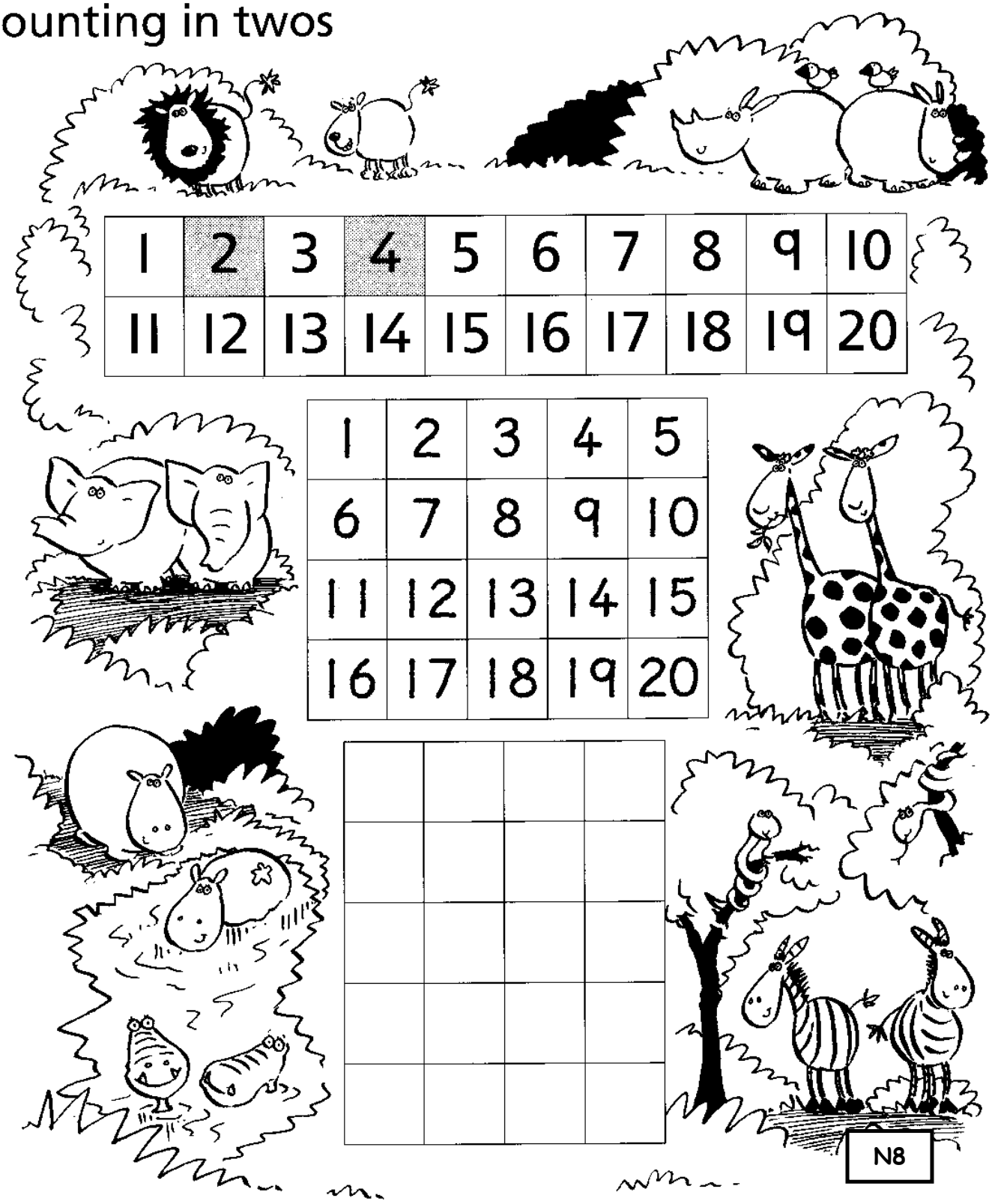

1	2	3	4	5	6	7	8	9	10
11	12	13	14	15	16	17	18	19	20

1	2	3	4	5
6	7	8	9	10
11	12	13	14	15
16	17	18	19	20

N8

Ferrante

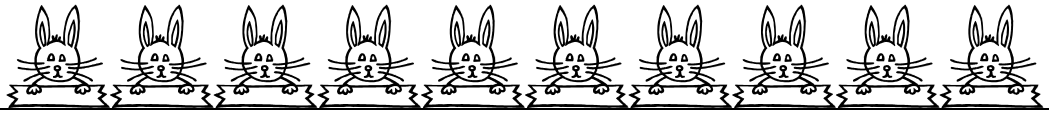

2 4 6 8 10 12 14 16 18 20 ears

Count in twos to find how many?

a) Ears: 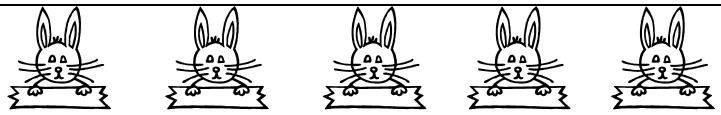

b) Wheels: 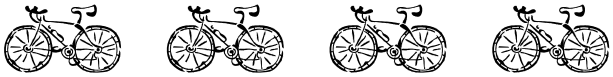

c) Eyes: 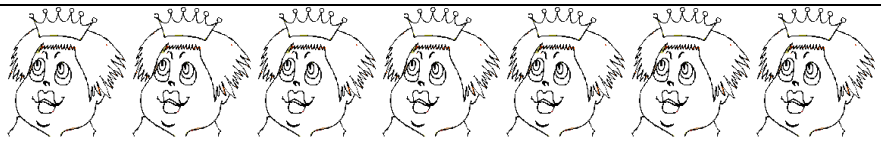

d) Feet: 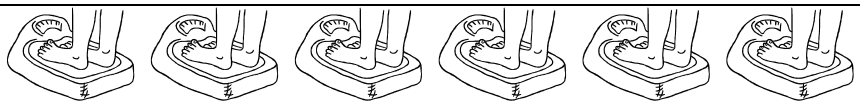

e) Mittens: 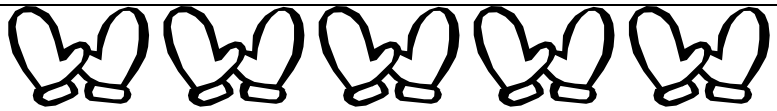

f) Hands: 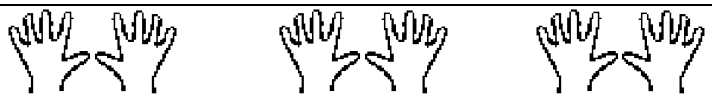

g) Socks: 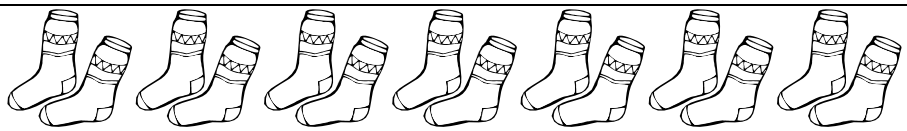

h) Shoes: 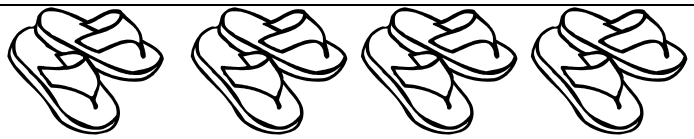

Ferrante

N8

Counting in twos

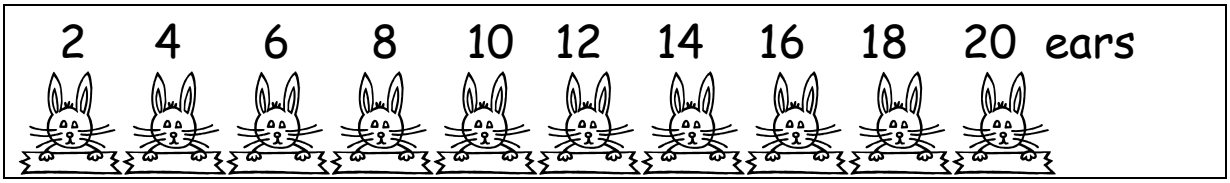

Fill in by counting in twos:

a) 2, _____, 6, _____, 10, _____, 14, _____, 18, _____.

b) 2, 4, 6, 8, _____, _____, _____, _____, _____, _____.

c)

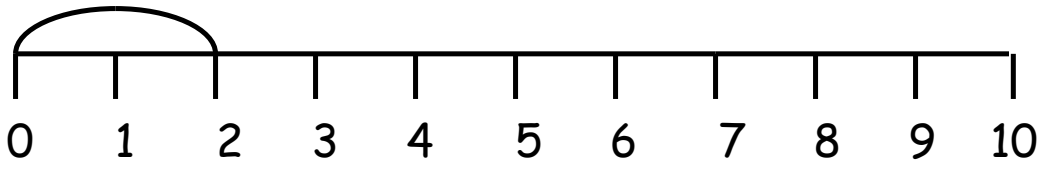

d)

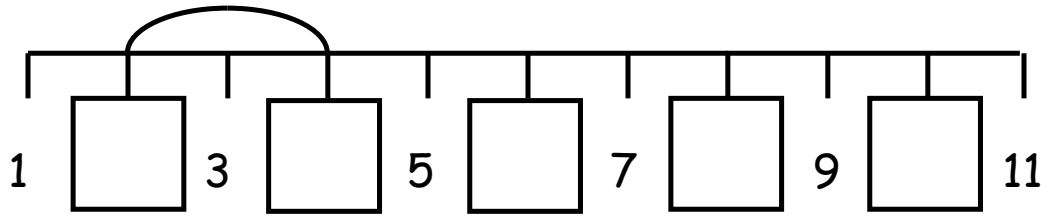

e)

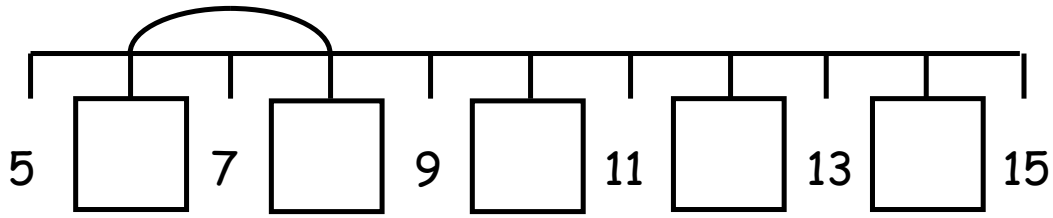

Ferrante

N8

Join the dots by counting in twos

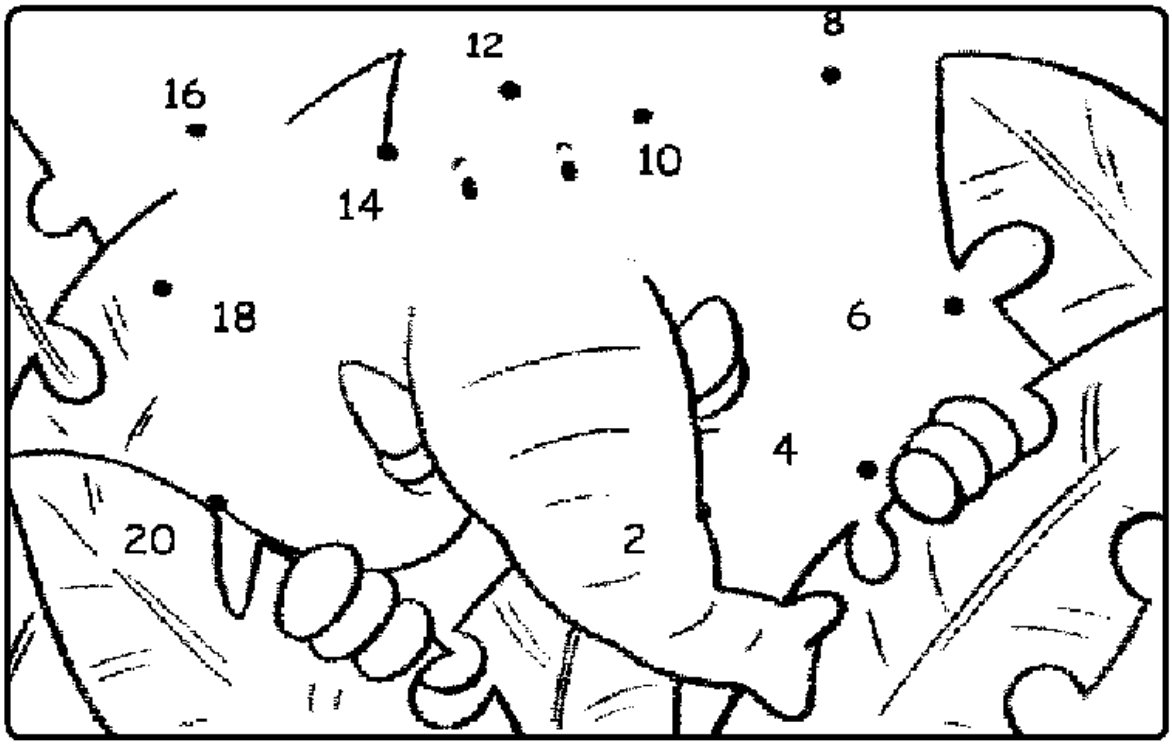

Fill in by counting in twos

6		10			
3		7			
2			8		
1			7		
4	6				
5					15

Ferrante

Complete each sentence by writing the missing numbers.

N9

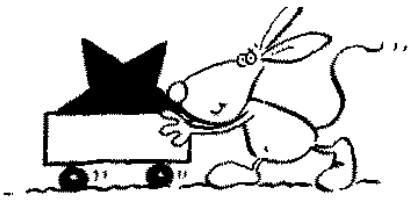

tens and ones

17	=	1	tens and	7	ones
13	=		tens and		ones
	=	1	tens and	4	ones
19	=		tens and		ones
23	=		tens and		ones
	=	2	tens and	6	ones
28	=		tens and		ones

Ferrante

N9

Draw some more cubes and find out how many?

How many?	Tens and ones	Number
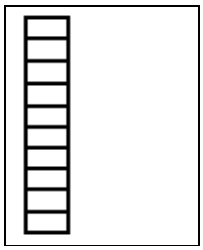	_____ ten and _____ ones	
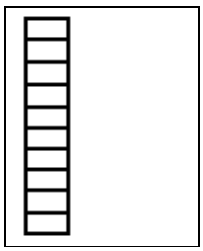	_____ ten and _____ ones	
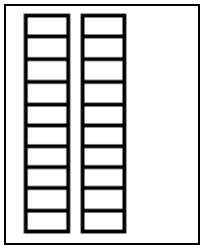	_____ tens and _____ ones	
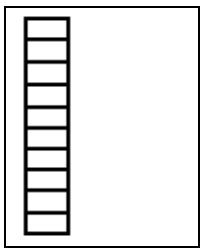	_____ ten and _____ ones	
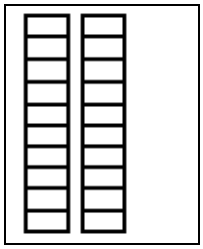	_____ tens and _____ ones	

Ferrante

N9

Draw some more cubes and find out how many?

How many?	Tens and ones	Number
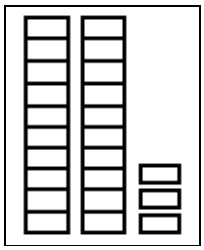	_____ tens and _____ ones	
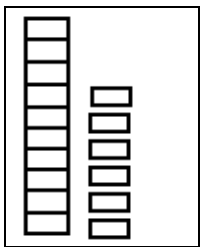	_____ ten and _____ ones	
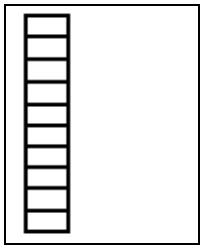	_____ ten and _____ ones	16
	2 tens and 5 ones	

Draw your own tens and ones and write the number:

	_____ tens and _____ ones	

Ferrante

N9

How much money do I have?

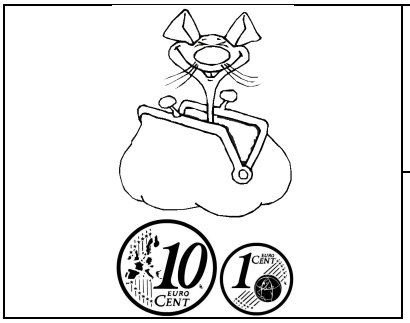

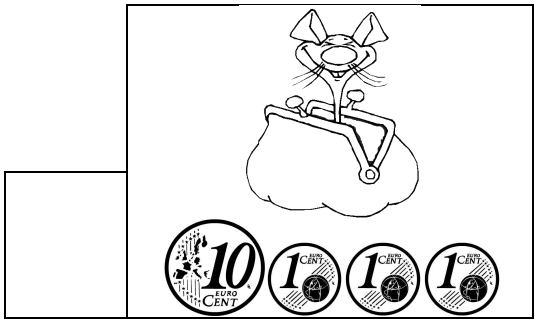

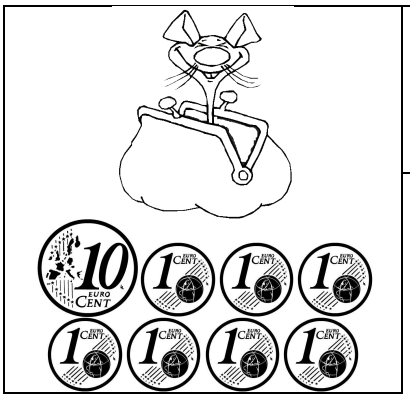

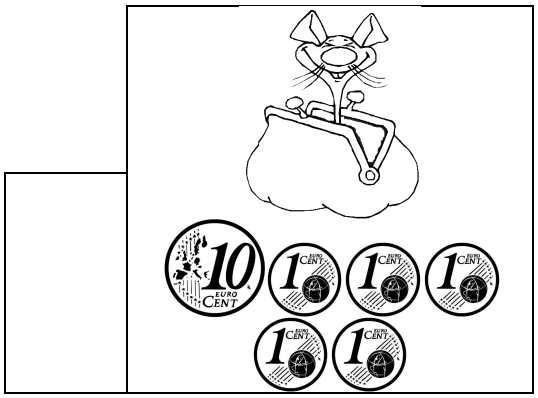

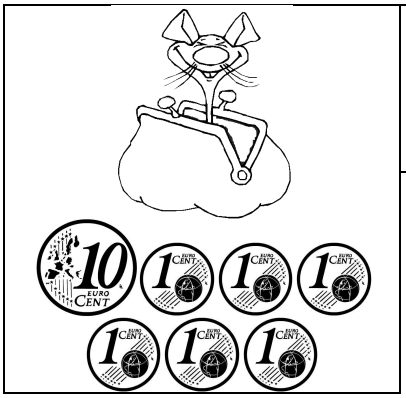

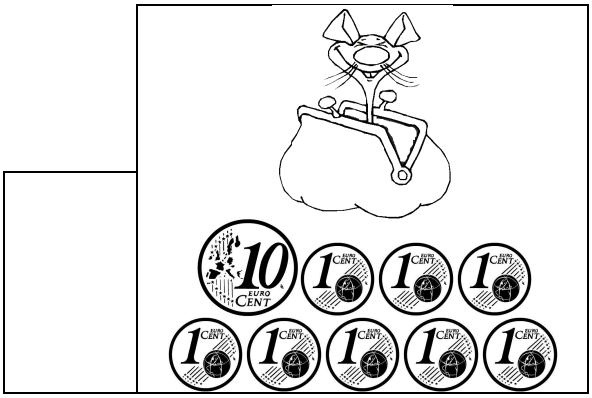

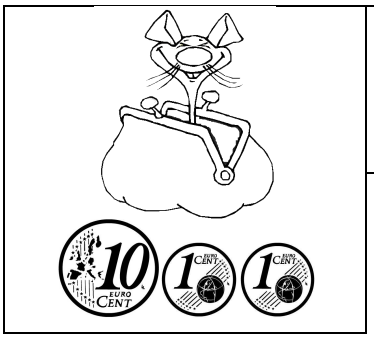

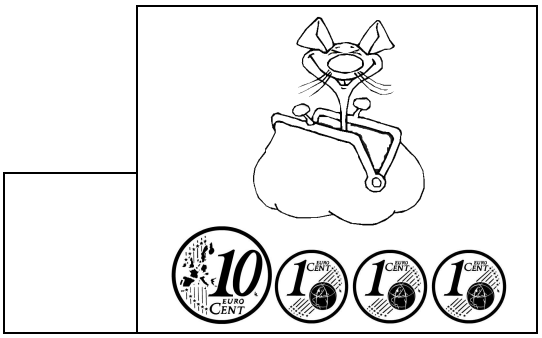

Ferrante

N9

Draw 1c coins to make up the amount shown:

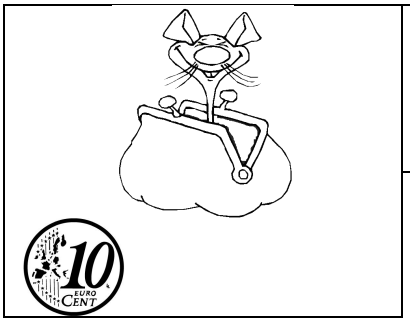

12c

18c

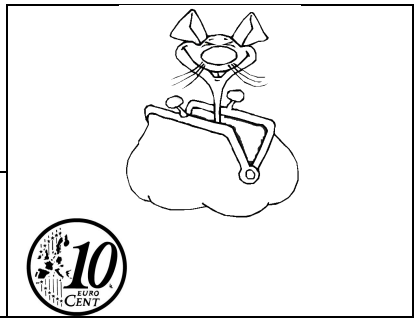

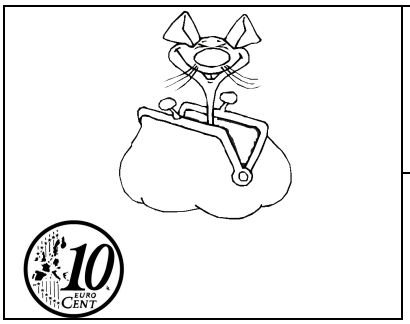

19c

14c

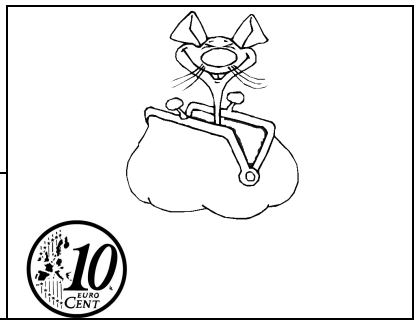

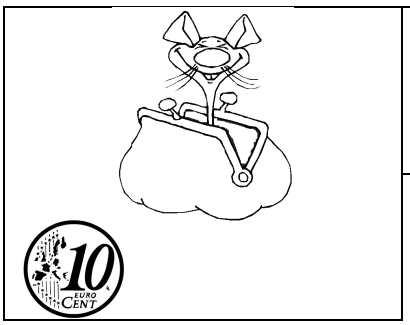

16c

11c

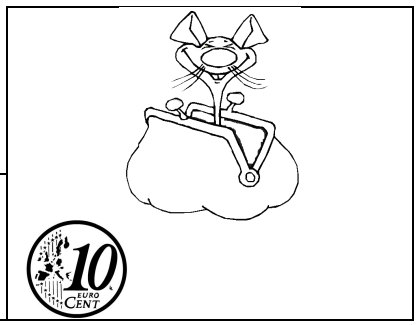

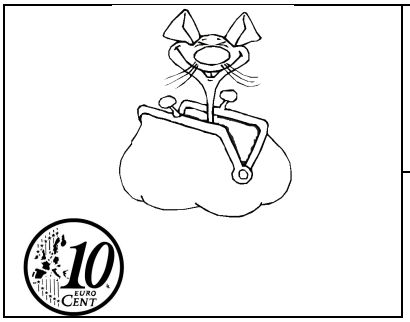

15c

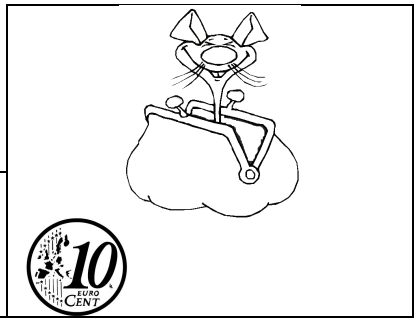

13c

Draw your own purse. Write how much money you have and draw the coins.

Ferrante

1. ☐ 2. ☐ 3. ☐ 4. ☐

☐/4

Write the missing numbers.

5. 2 4 6 ☐ 10 ☐ 14

6. 20 18 16 ☐ ☐ 10

☐/4

7.

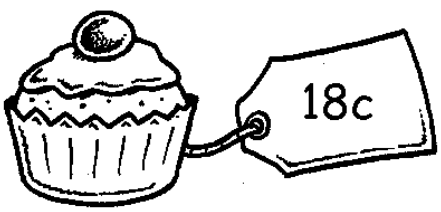

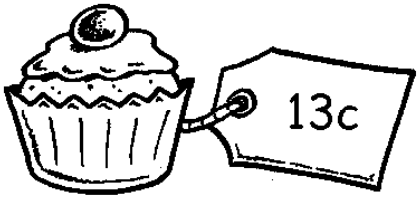

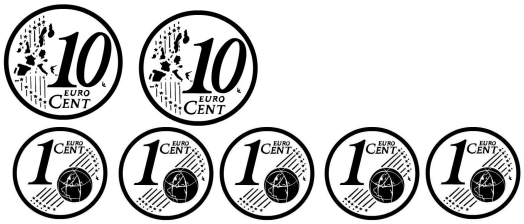

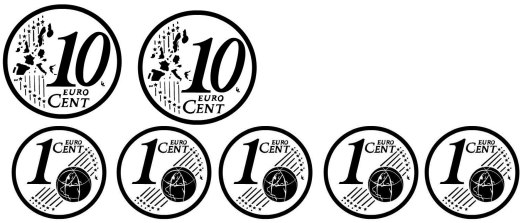

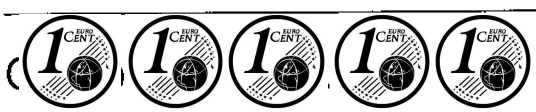

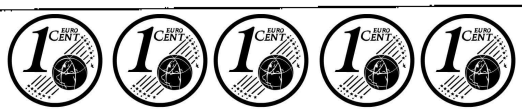

Circle the exact coins you need.

☐/2

8. 10 + ☐ = 16

9. 10 + ☐ = 14

10. ☐ + 5 = 15

11. 10 + ☐ = 17

☐/4

Score: ☐/14 Total: ☐

Ferrante