N13

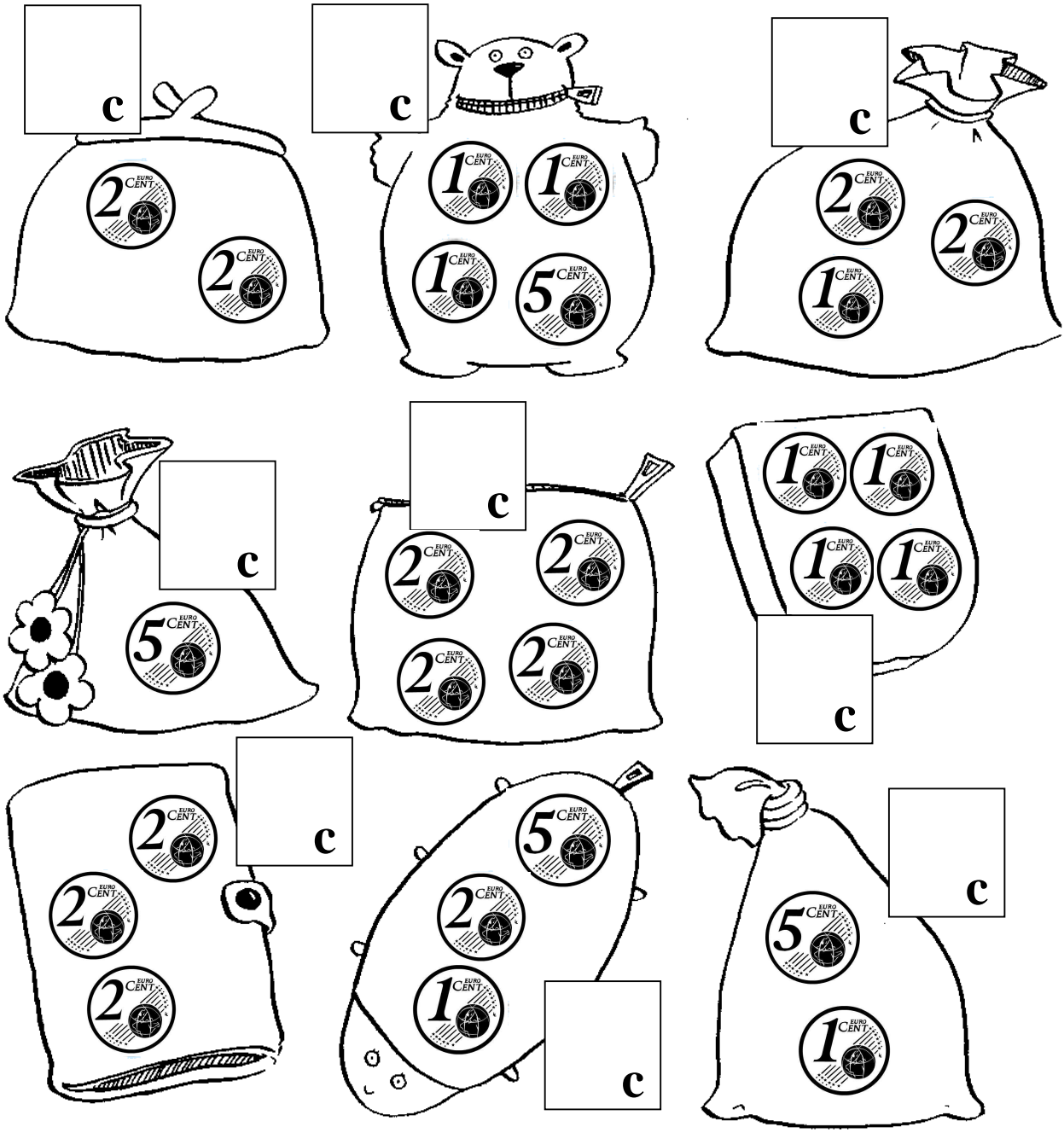

Write how much in each purse.
Join the purses which have the same amounts.

coins

Ferrante

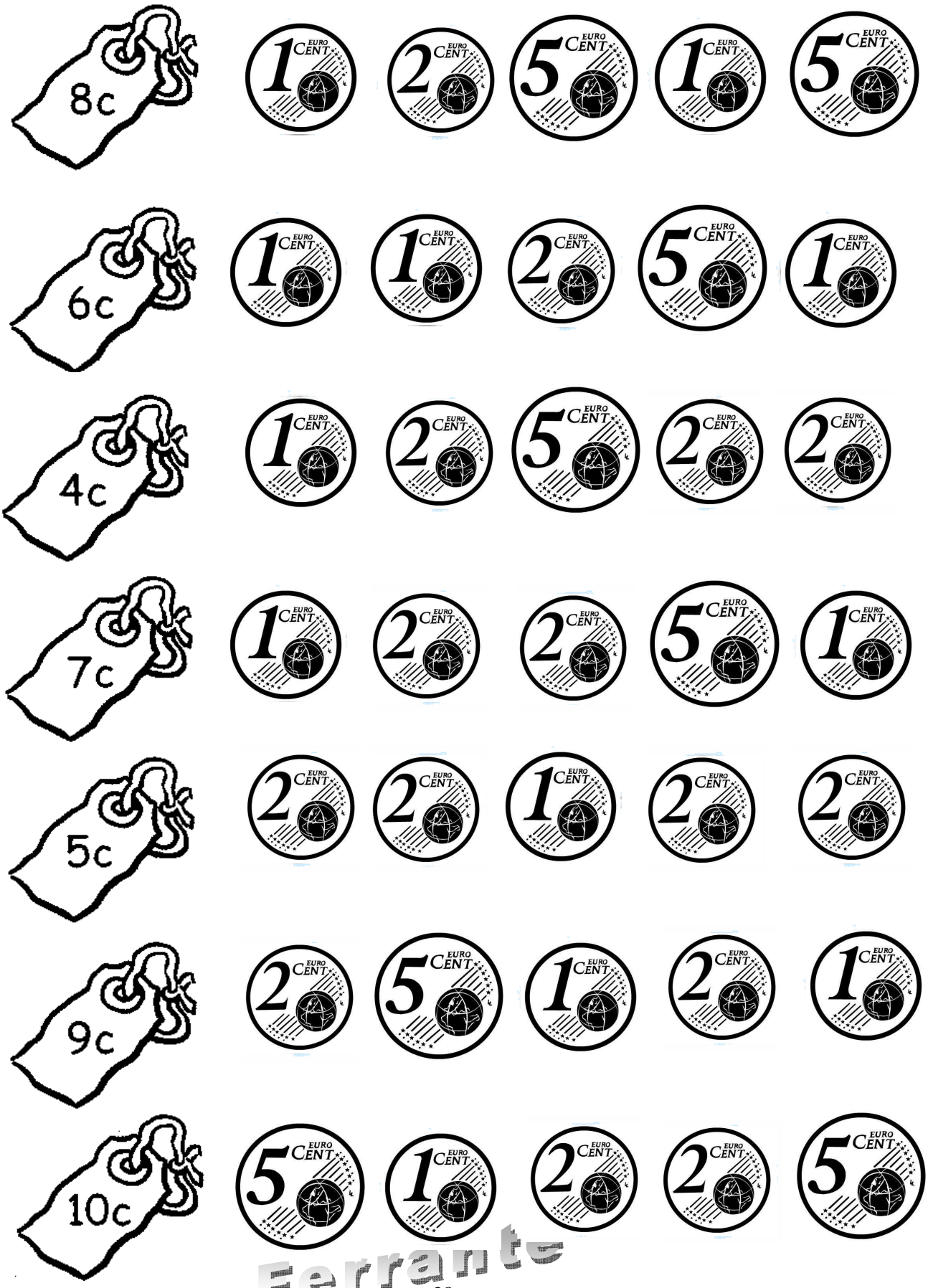

Select the coins.

N13

Ferrante

Choose two or more coins to buy each toy.

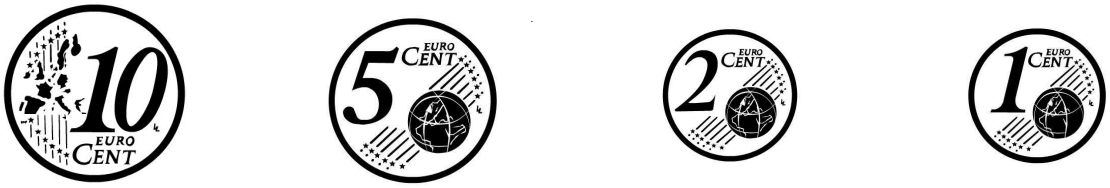

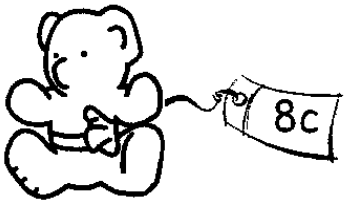

5c + 2c + 1c = 8c

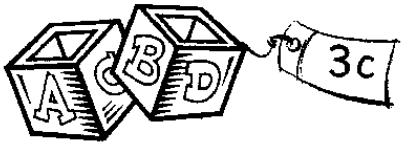

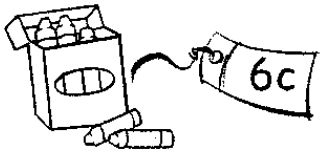

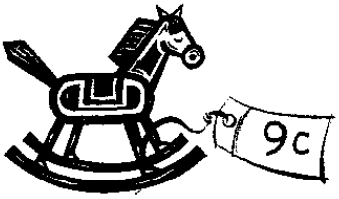

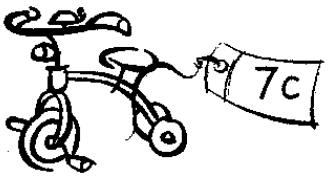

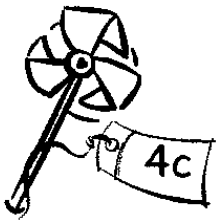

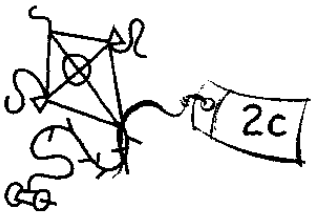

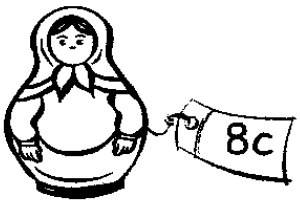

Ferrante

Use 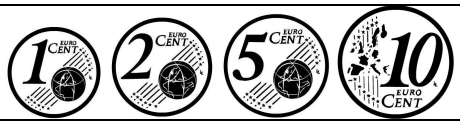 coins to buy these items.

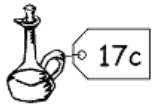 17c	
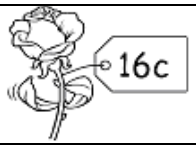 16c	
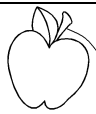 14c	
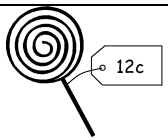 12c	
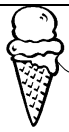 11c	
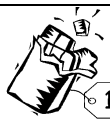 19c	
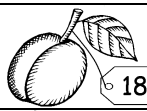 18c	
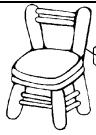 17c	
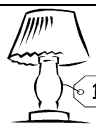 13c	
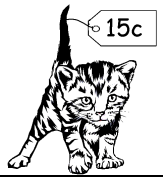 15c	

Draw an item. Then give it a price and draw the coins.	

Ferrante

Use 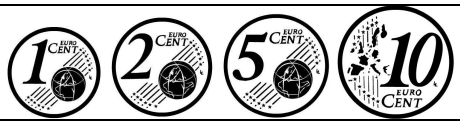

coins to buy these items.

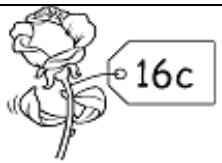	
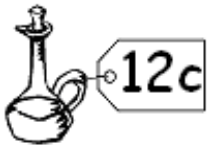	
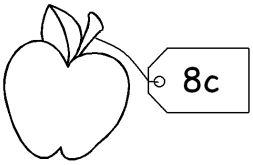	
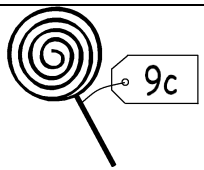	
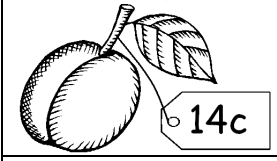	
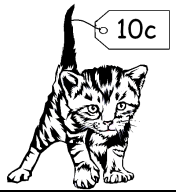	

	Draw the coins
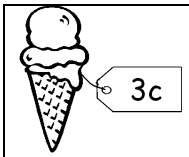 and 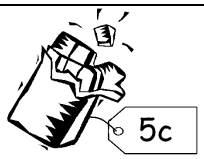 costs	
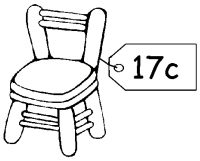 and 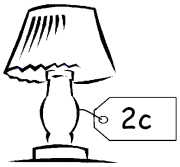 costs	

Ferrante

N13

Use 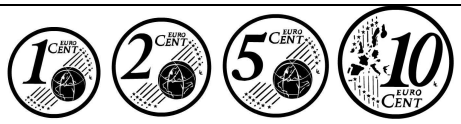 coins to buy these items.

Think of a different way to pay for the items!

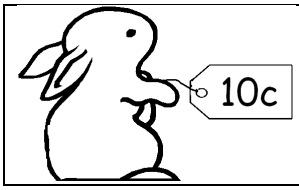	1.
	2.

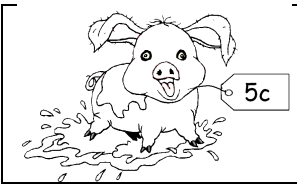	1.
	2.

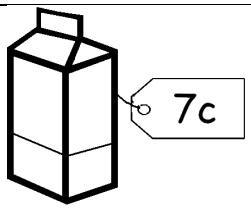	1.
	2.

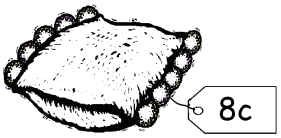	1.
	2.

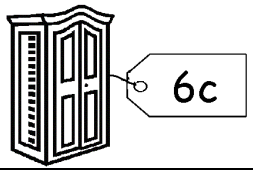	1.
	2.

Draw an item and give it a price. Think of different ways to pay for it. 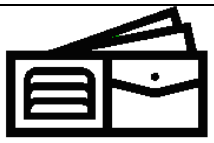	
	1.
	2.
	3.

Choose two items. How much do they cost altogether?

Use 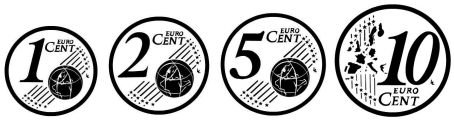 coins to buy these items.

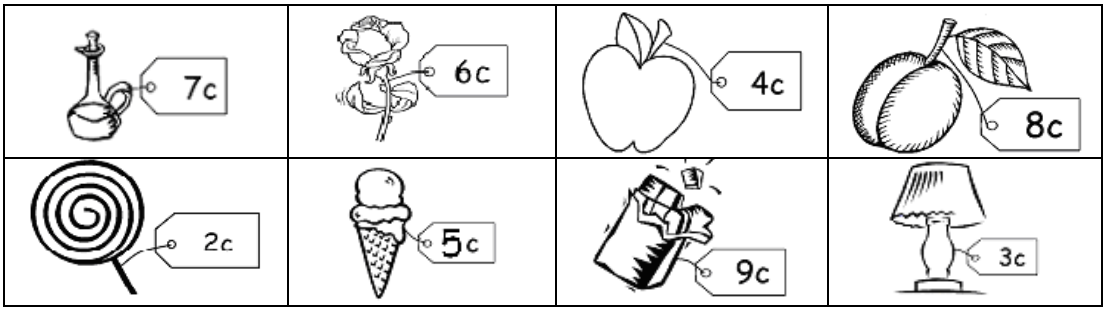

Draw the items.	How much altogether?	Draw the coins.
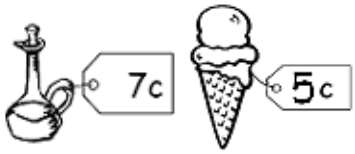	7c + 5c = 12c	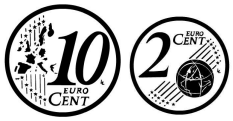

N14

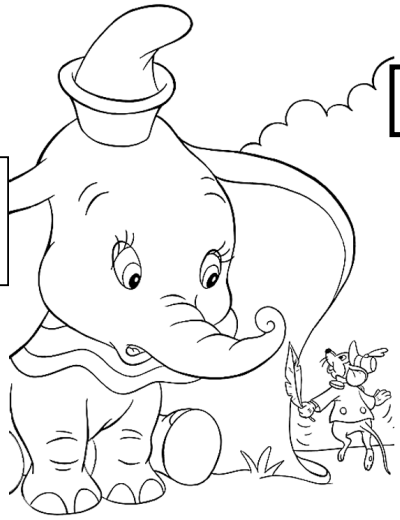

Write a number in each blank card so that each pair makes ten.

making ten

3 7 1 2 0 4 8 10 6 5 9

Ferrante

1. ☐ 2. ☐ 3. ☐ 4. ☐

☐/4

5.

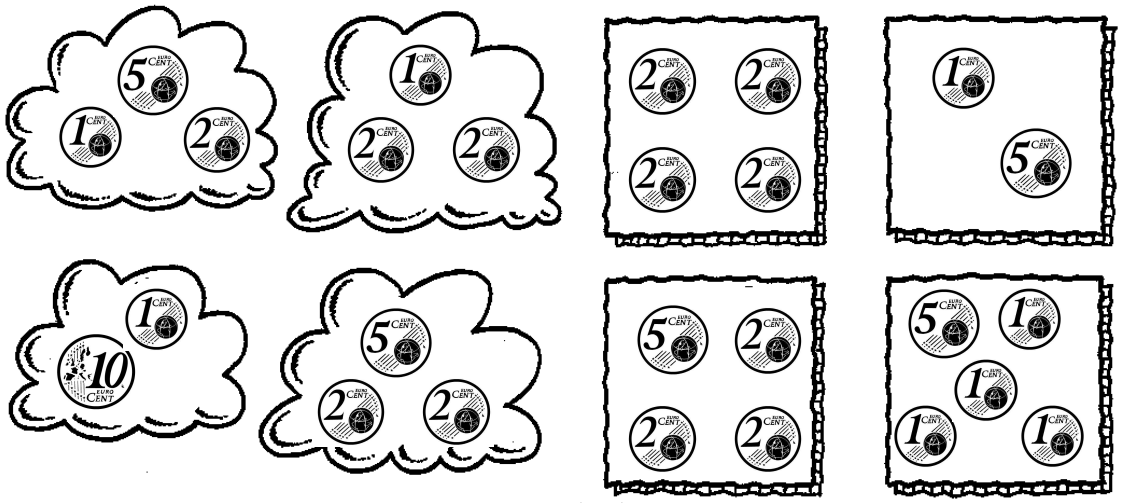

Join each cloud to the matching square.

☐/4

Write the missing numbers.

6. ☐ + 4 = 10

7. 5 + ☐ = 10

8. 10 = 7 + ☐

9. 10 = ☐ + 2

☐/4

Circle the pairs that make 10.

10. 7 4

11. 3 6

12. 0 10

13. 8 3

14. 1 9

15. 6 4

☐/6

Score: ☐/18 Total: ☐

Ferrante