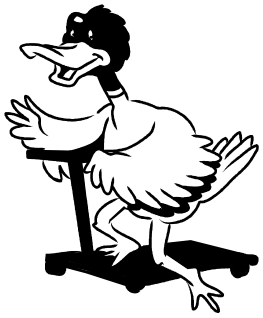

Write the row totals and column totals.

N20

adding three numbers

1	3	2
4	2	1
3	2	4

5	3	2
3	1	6
4	3	5

3	2	5
1	7	4
2	6	1

5	8	3
3	2	7
9	1	6

Ferrante

N20

Match the sums with their answers

9 + 4 + 6 =	7 + 5 + 4 =	7 + 5 + 3 =	3 + 8 + 6 =

15 16 17 19

2 + 10 + 1 =	5 + 5 + 4 =	4 + 4 + 4 =	8 + 5 + 4 =

14 17 13 12

☺ Make up your own additions with three numbers.

Ferrante

1. ☐ 2. ☐ 3. ☐ 4. ☐

☐/4

Circle **3** coins to make each amount.

5. 8c

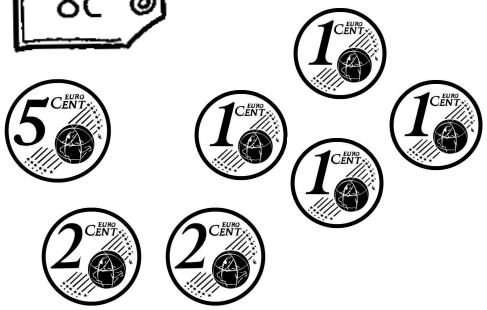

6. 12c

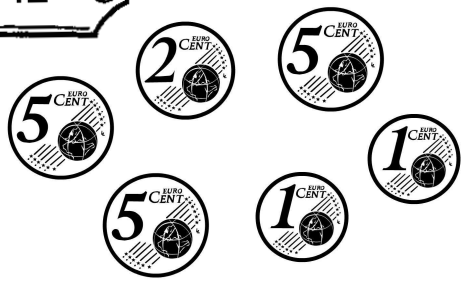

☐/2

7.

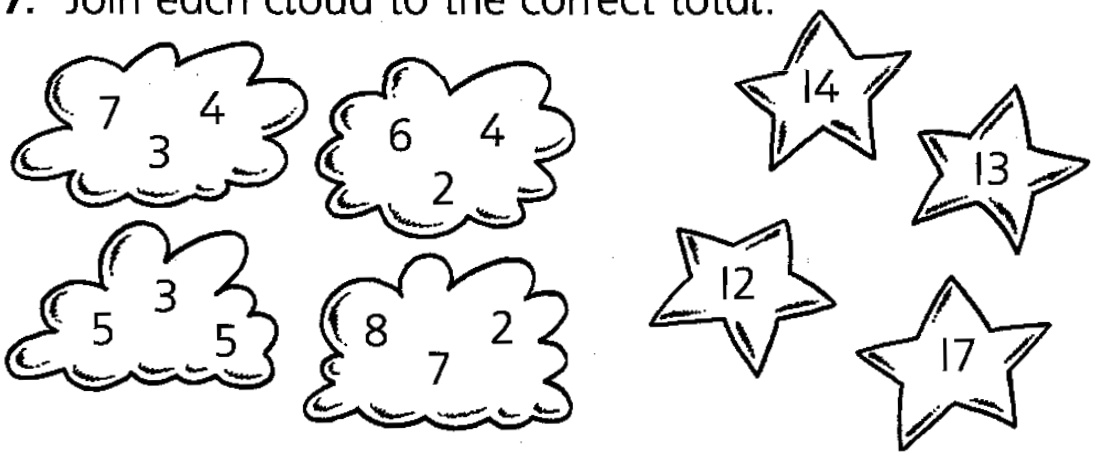

Join each cloud to the correct total.

☐/4

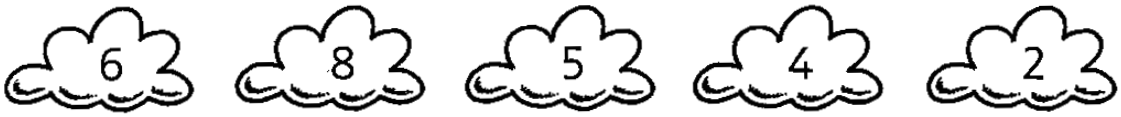

Choose numbers to make each addition correct.

8. ☐ + ☐ + ☐ = 18 **9.** ☐ + ☐ + ☐ = 16

☐/4

Score: ☐/14 Total: ☐

Ferrante

Colour the **even** amounts **red** and the **odd** amounts **blue**.

	How many?
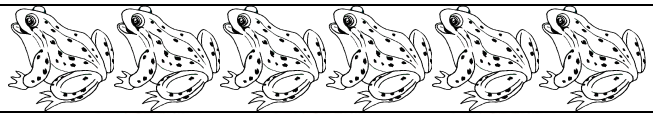	
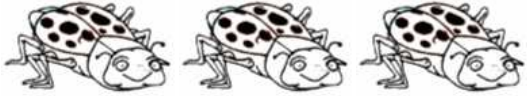	
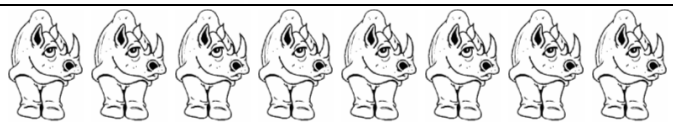	
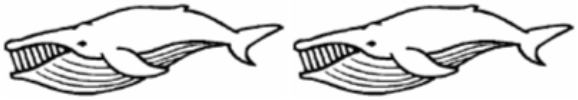	
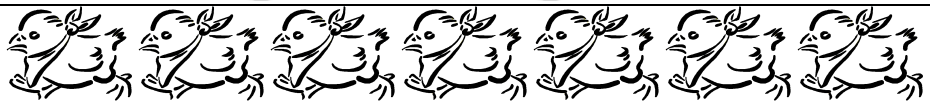	
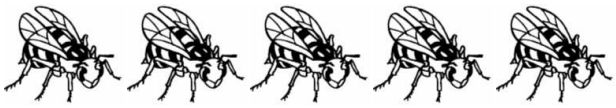	
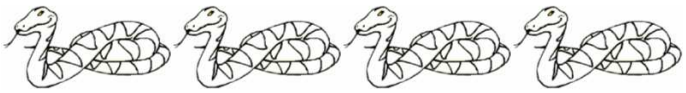	
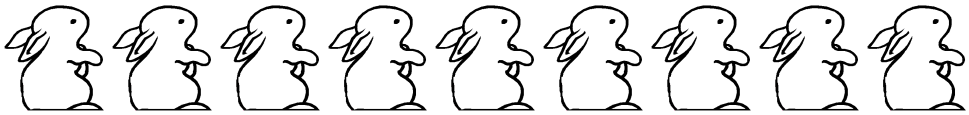	
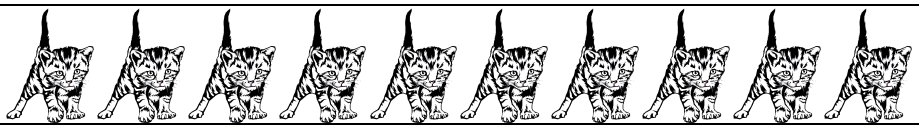	

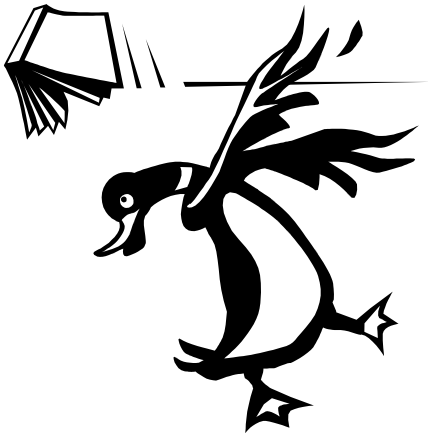

Colour the correct answer:

2 is an [even] [odd] number.

7 is an [even] [odd] number.

5 is an [even] [odd] number.

4 is an [even] [odd] number.

Odd and Even

N22

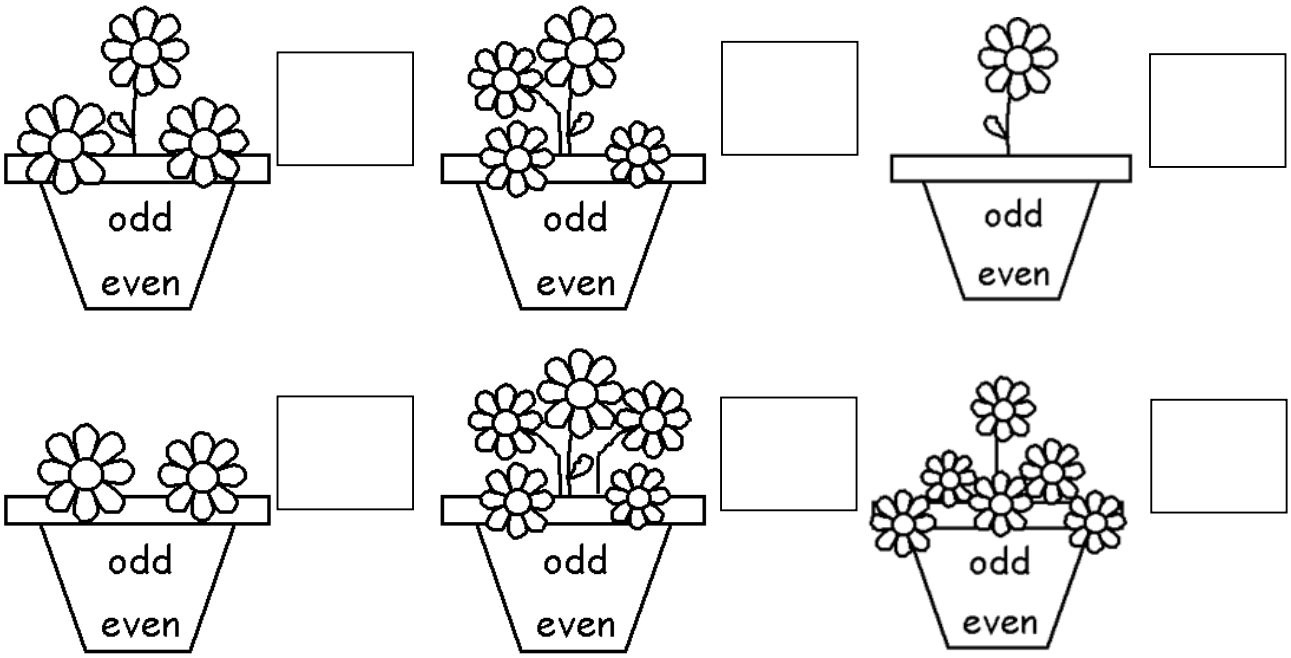

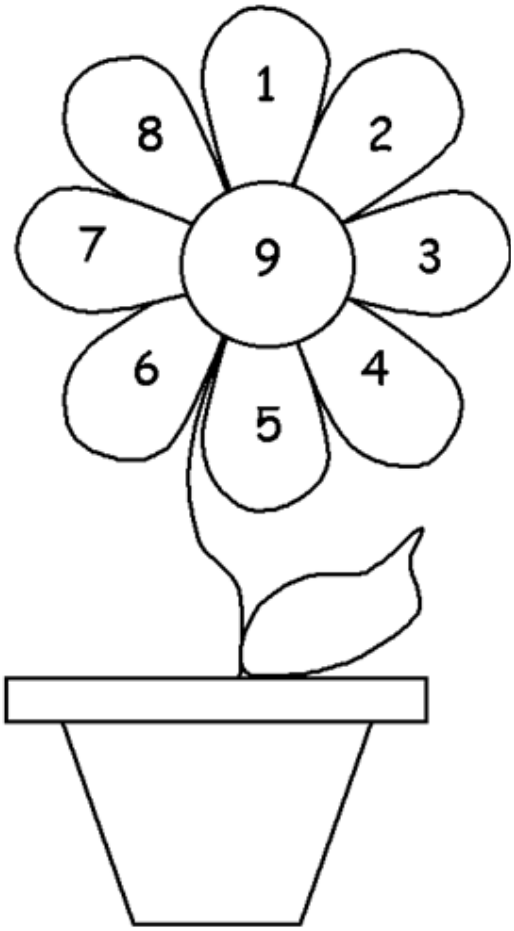

- Colour and count the flowers.
- Write how many flowers there are in the box.
- Circle odd or even.

www.KidZone.ws

1. Colour the even numbers blue.
2. Colour the odd numbers yellow.
3. Write the even numbers:

   ___ ___ ___ ___

4. Write the odd numbers:

   ___ ___ ___ ___ ___

Ferrante

N22

Odd and even numbers

Draw the spots on the back of the ladybird, one on each side to show if the number is odd or even.

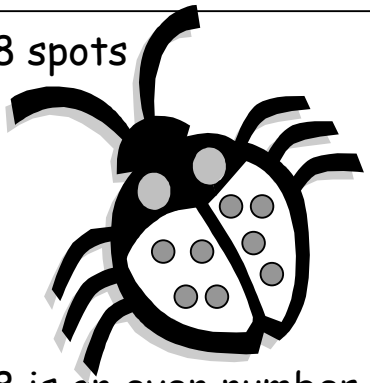

8 spots

8 is an even number.

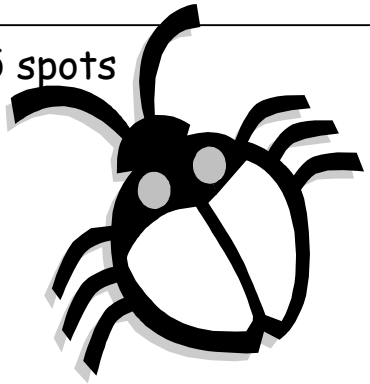

5 spots

5 is an _____number.

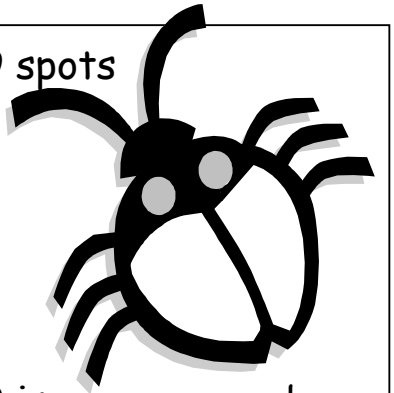

9 spots

9 is an _____number.

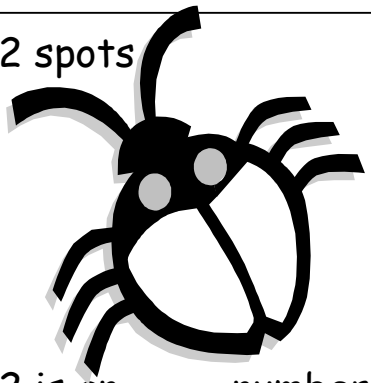

12 spots

12 is an _____number

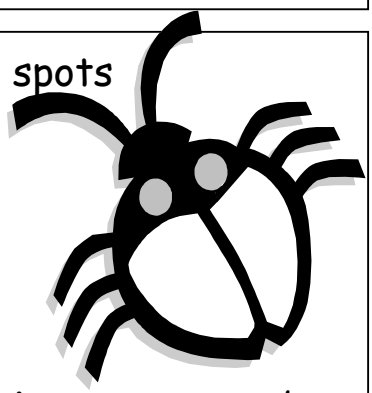

10 spots

10 is an _____number

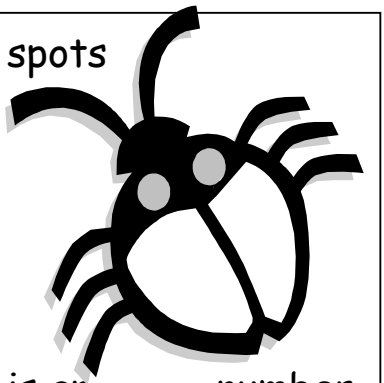

3 spots

3 is an _____ number

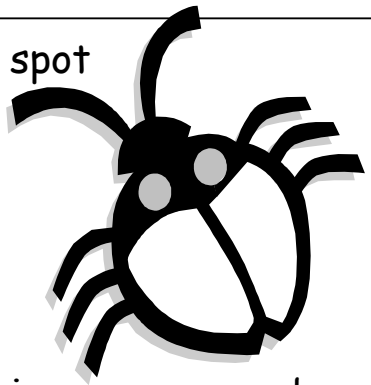

1 spot

1 is an _____ number.

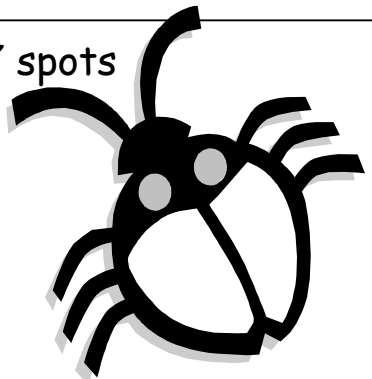

7 spots

7 is an _____number.

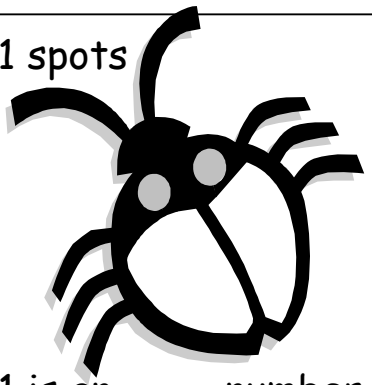

11 spots

11 is an _____number

Ferrante

Odd and Even

N22

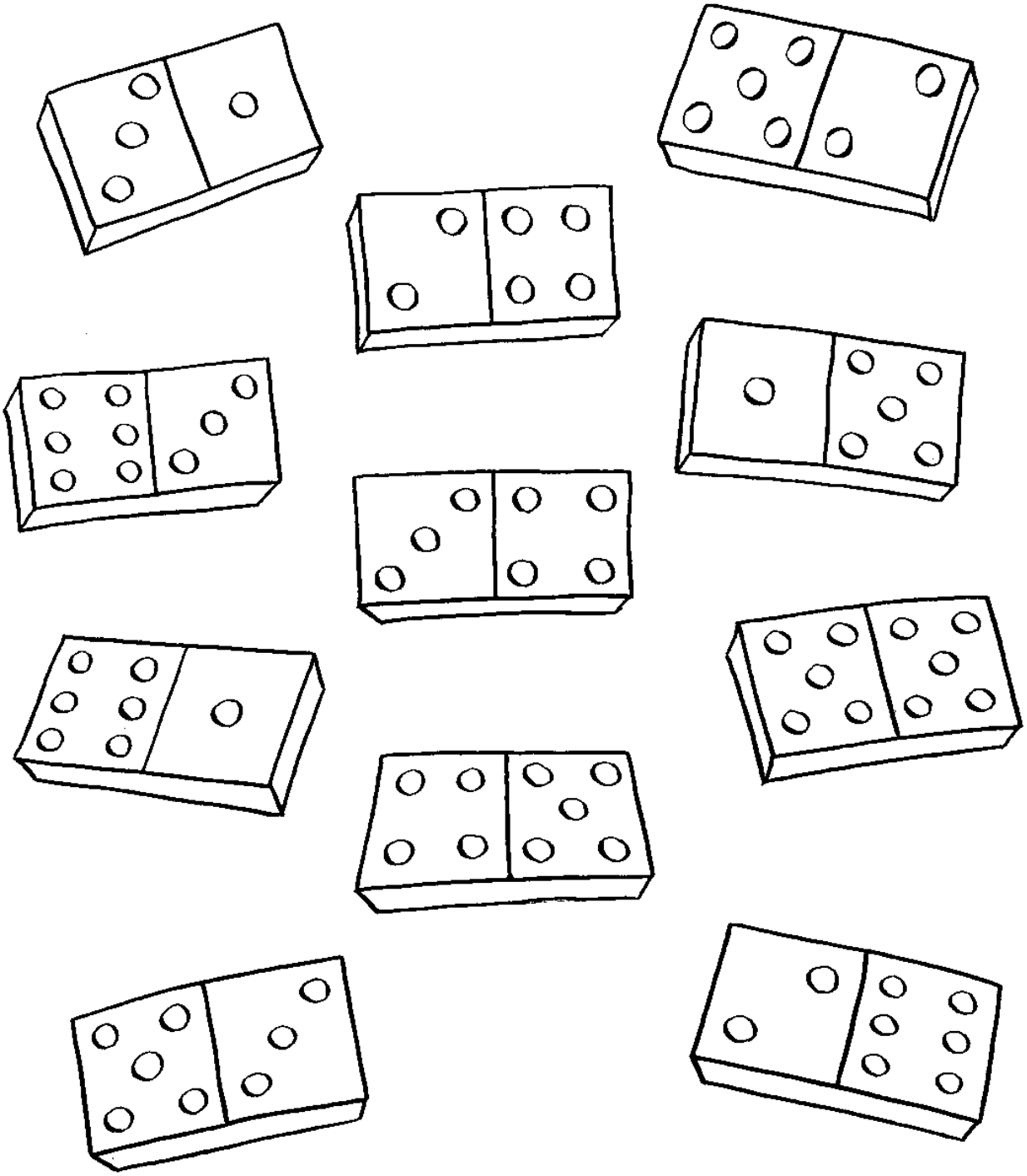

Colour the dominoes…

- **Blue** if they have an **even** number of spots on both sides
- **Pink** if they have an **odd** of spots on boths sides
- **Yellow** if they have an **even** number of spots on one side and an **odd** number of spots on the other side.

Ferrante

1. ☐ 2. ☐ 3. ☐ 4. ☐

☐/4

5. Write the missing even numbers.

2 4 6 ☐ ☐ ☐ 14 ☐

6. Write the missing odd numbers.

1 3 ☐ ☐ 9 11 ☐ ☐

☐/4

Write even or odd.

7. 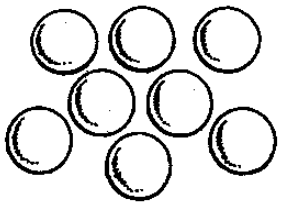

8. 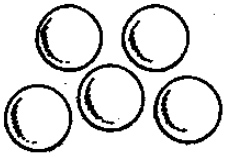

9. 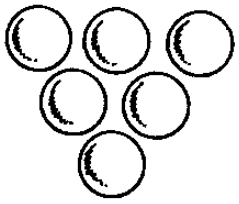

_____ _____ _____

☐/3

Draw dots on each domino to complete each set.

10. 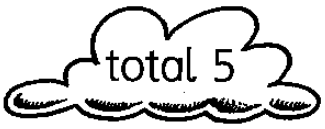

11. 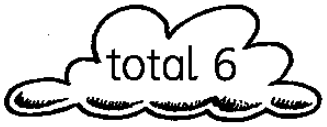

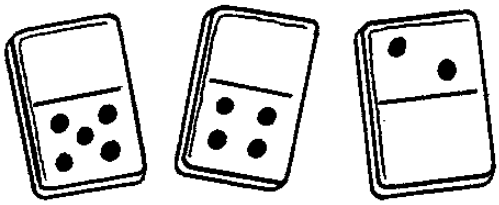

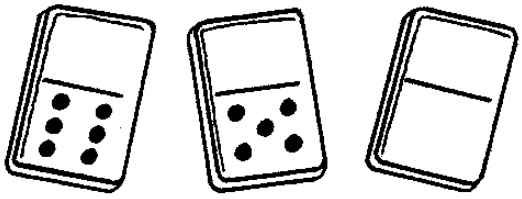

☐/4

Score: ☐/17 Total: ☐

Ferrante