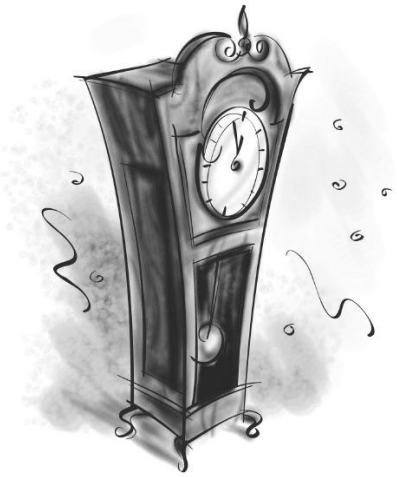

The Clock

M4

Look at me! I am a clock
Listen to my tick-a-tock

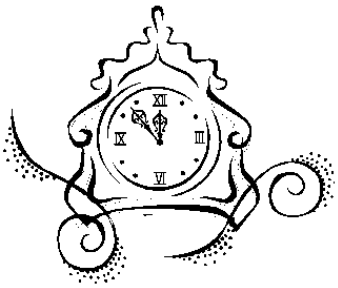

What's the time?

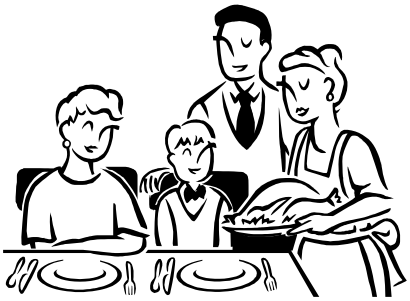

It's nearly noon
Dinner time is coming soon

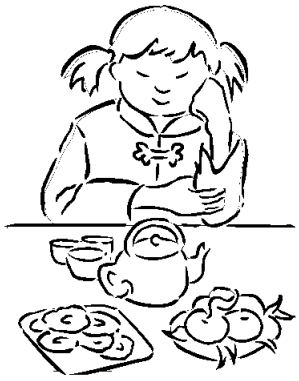

Now its' two
And now it's three
No it's four

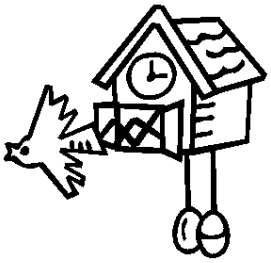

And time for tea

And now when all is done and said

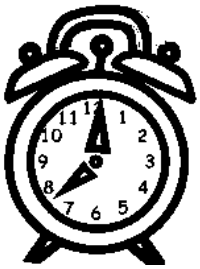

Eight o'clock and time for bed

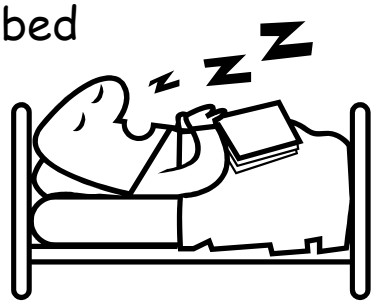

Ferrante

The Story of Time

M4

These are different clocks which people used as time went by. Can you label them?

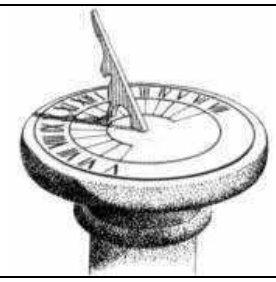	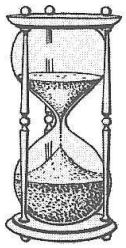
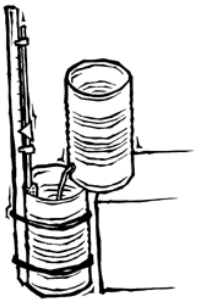	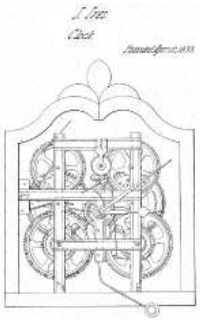
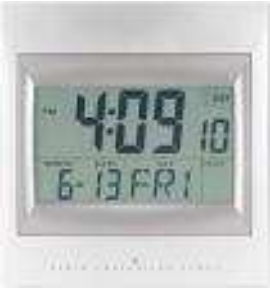	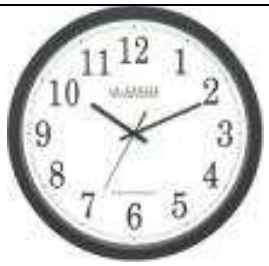

water clock	sundial
mechanical clock	analogue clock
digital clock	hourglass

Ferrante

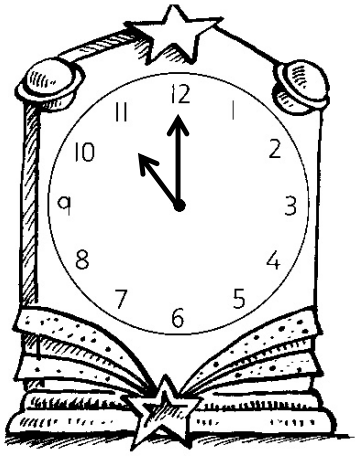

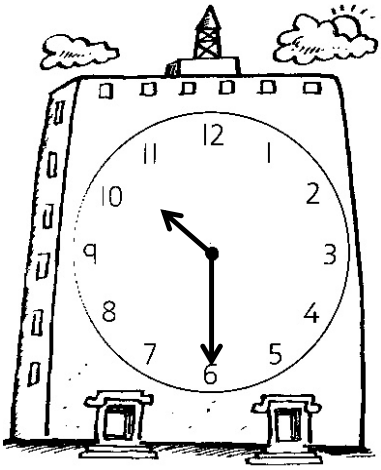

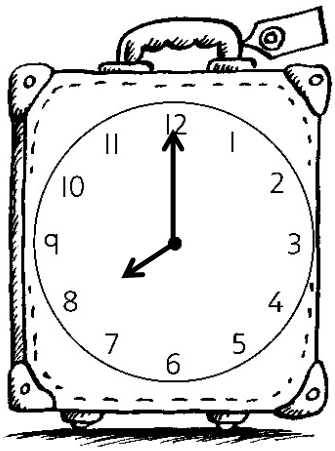

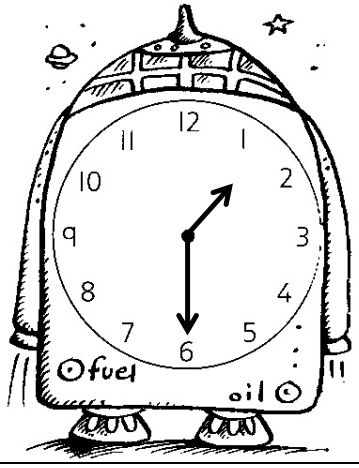

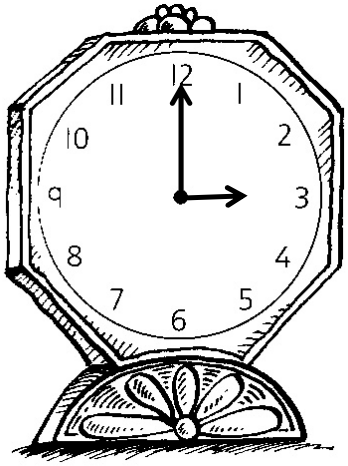

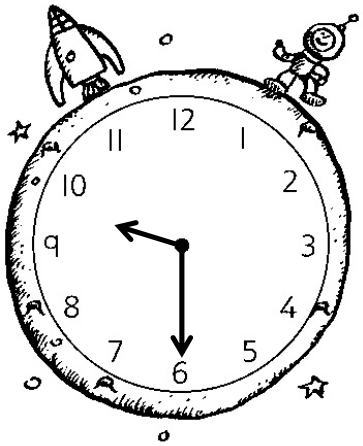

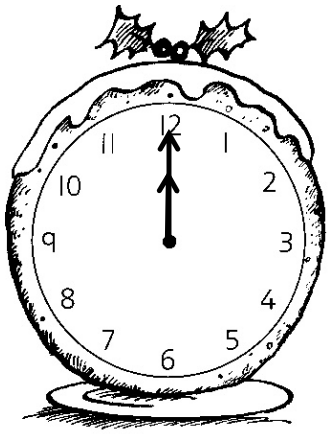

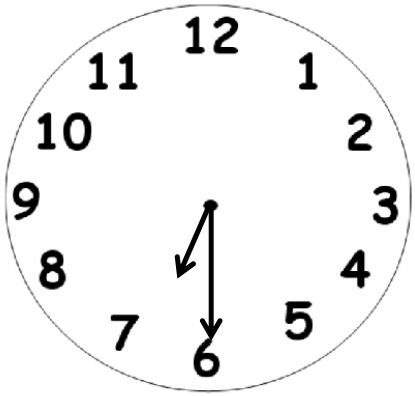

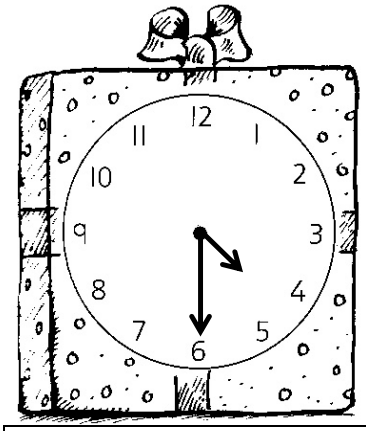

What's the time? ***o'clock*** **or** ***half past***

Ferrante

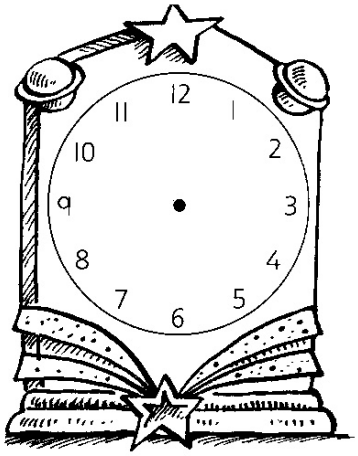

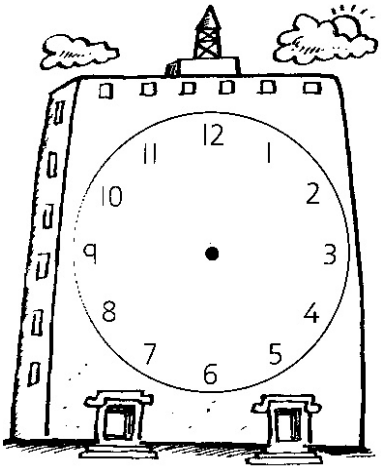

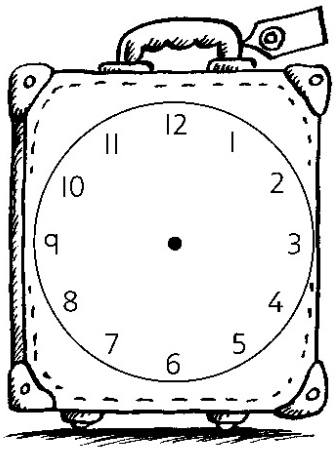

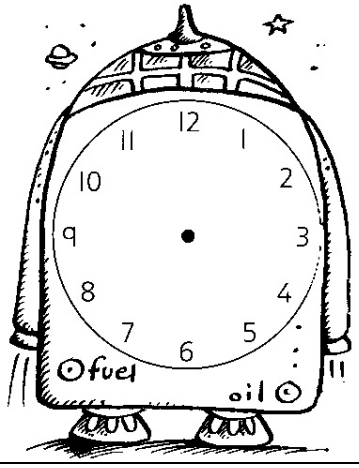

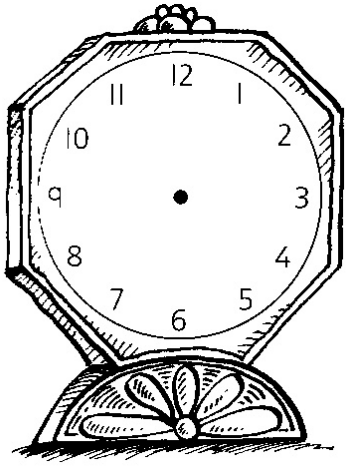

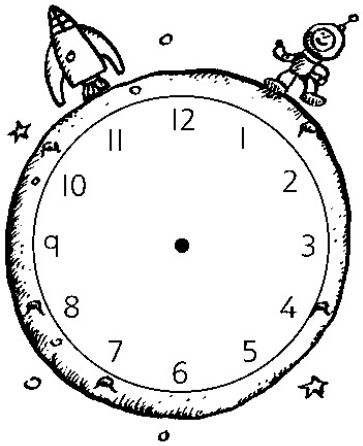

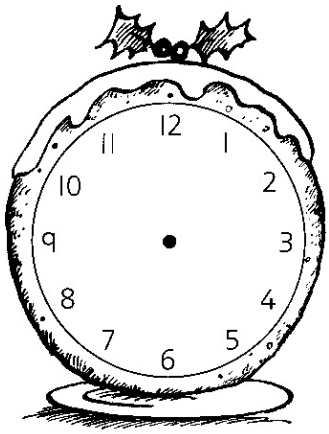

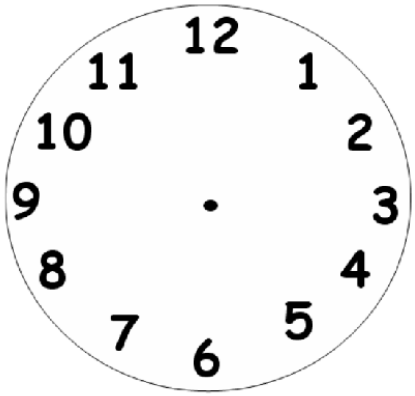

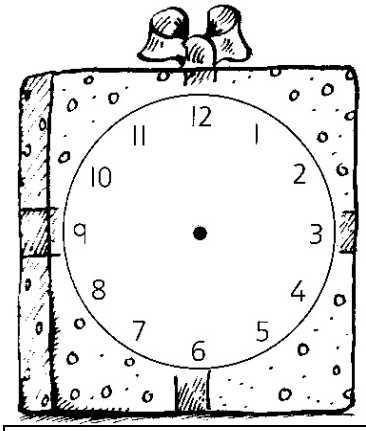

What's the time? ***o'clock*** **or** ***half past***

Ferrante

A) Write the story in order on your copybook.

1. I go to school at eight o'clock in the morning. 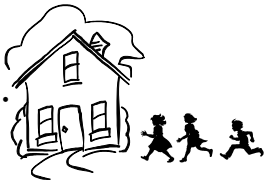
2. I eat my lunch at twelve o'clock. 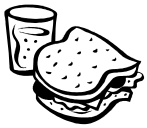
3. My mum goes shopping 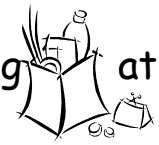 at four o'clock in the afternoon.
4. I go to sleep at seven o'clock in the evening. 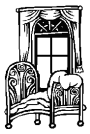
5. My brother has 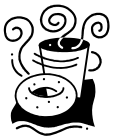 breakfast at nine o'clock.
6. I play with my friends at five o'clock in the afternoon. 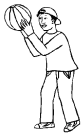

B) Write these times in order, from earliest to latest

half past seven
half past six
nine o'clock
six o'clock
half past nine
eight o'clock
seven o'clock
half past eight

Ferrante

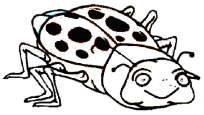

Help the ladybird to draw the hands on the clocks to show the correct time:

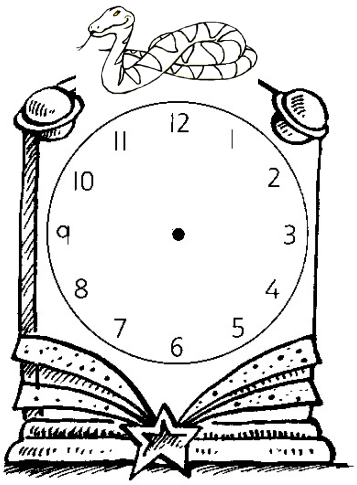

twelve o'clock

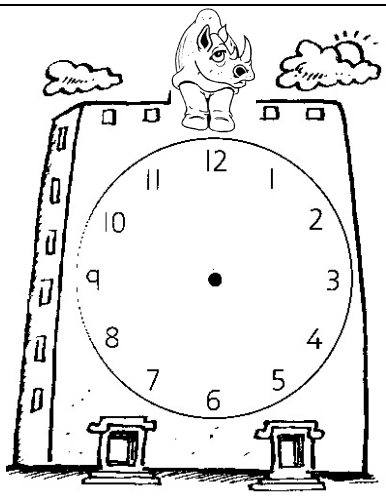

three o'clock

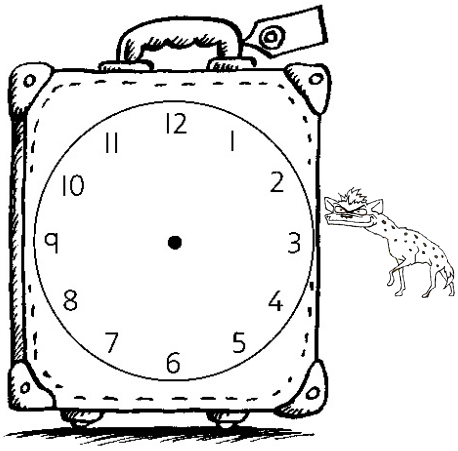

one o'clock

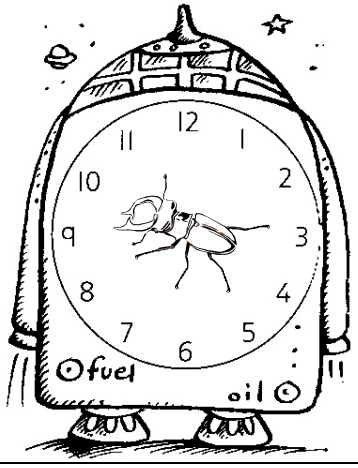

seven o'clock

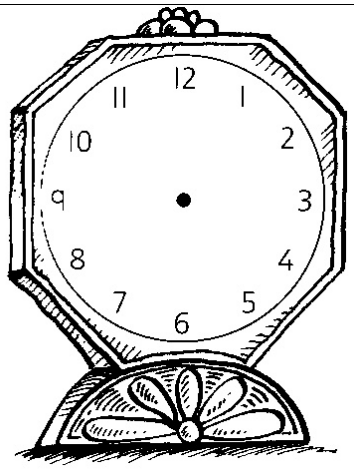

eleven o'clock

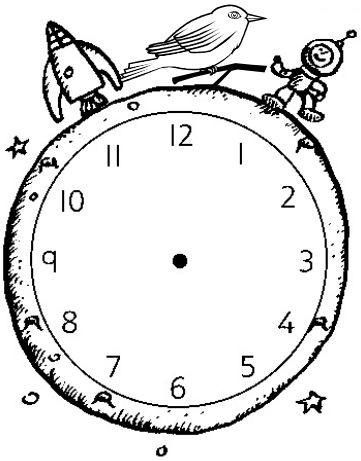

nine o'clock

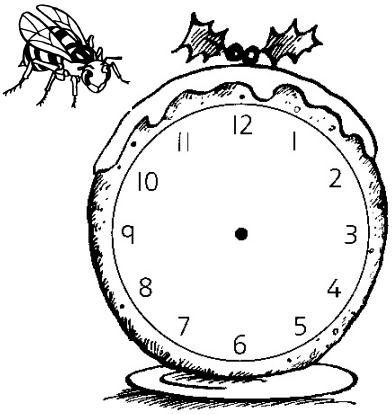

six o'clock

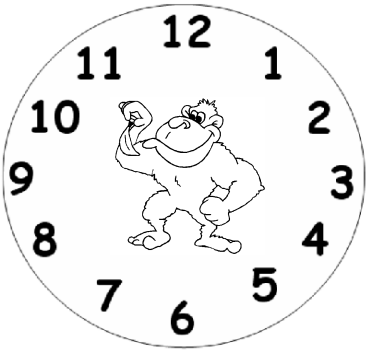

two o'clock

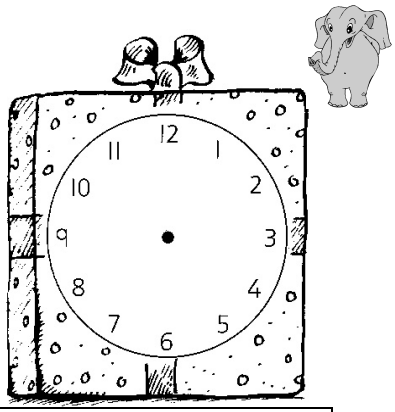

four o'clock

Ferrante

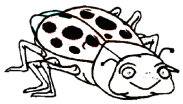

Help the ladybird to write the correct time underneath the clocks:

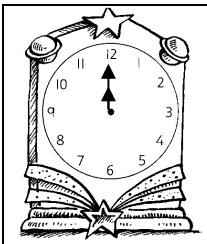
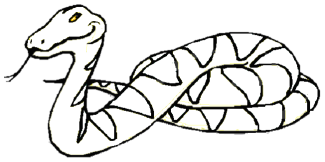

The lady bird met a snake at _____.

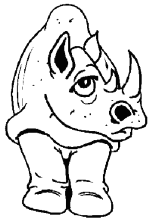
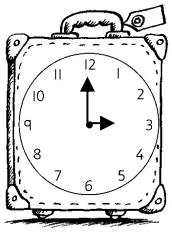

The ladybird met a rhino at _____.

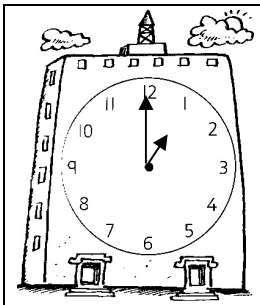
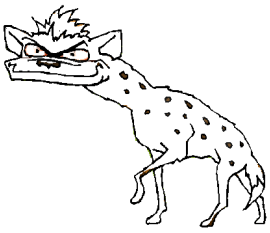

The ladybird met a hyena at _____.

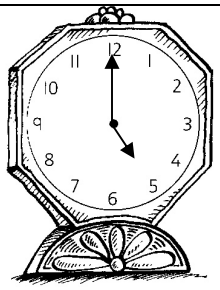
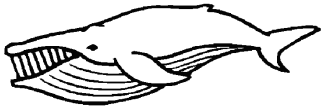

The ladybird met a whale at _____.

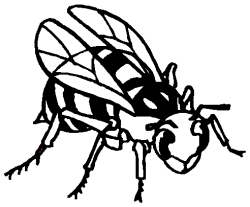
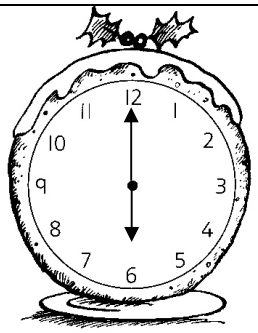

The ladybird met a wasp at _____.

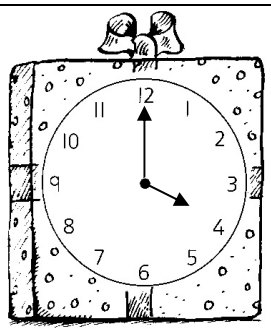
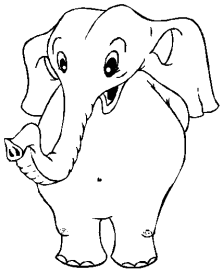

The ladybird met an elephant at _____.

Draw your own clock and write the time you prefer most!	

Ferrante

Fill in the time (o'clock or half past).

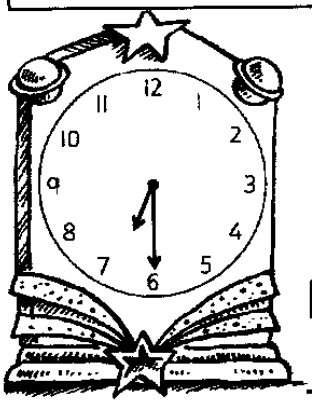

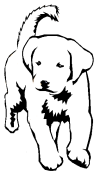

The dog wakes up at _____.

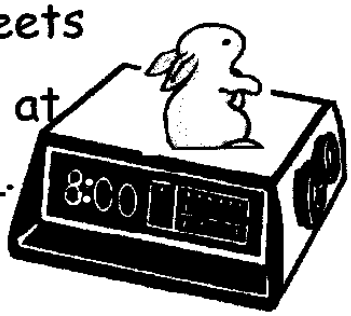

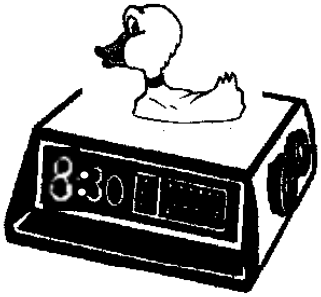

He walks and meets his friend the rabbit at _____.

At_____ they go near the pond to see a duck.

At_____ sheep comes along.

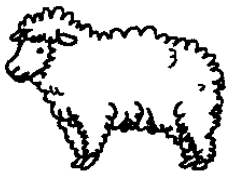

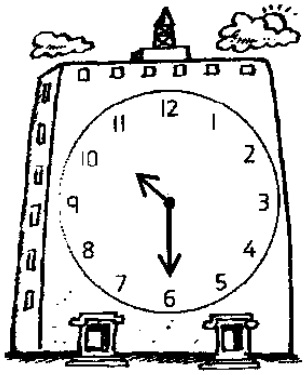

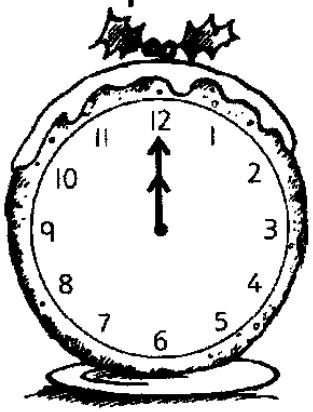

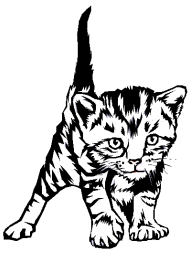

At_____ a cat drinks some milk.

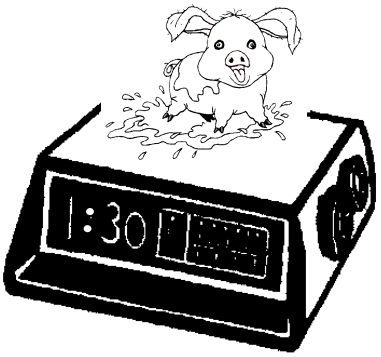

At_____ pig has fun with his friends.

Ferrante

1. ☐ 2. ☐ 3. ☐ 4. ☐

☐/4

5.

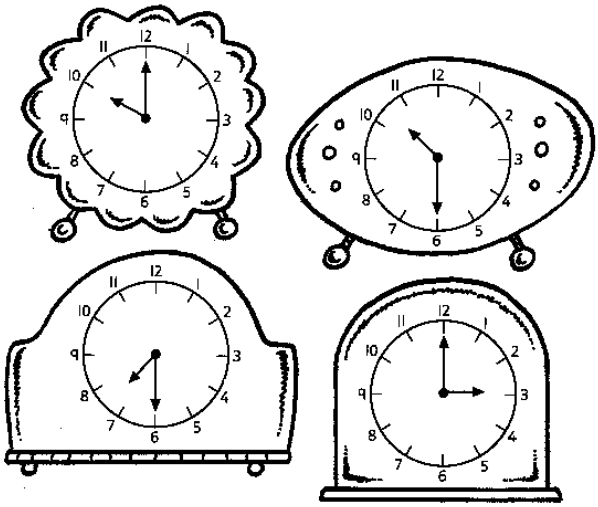

Join each clock to the correct label.

three o'clock

half past seven

ten o'clock

half past ten

☐/4

Write the time on each clock.

6.

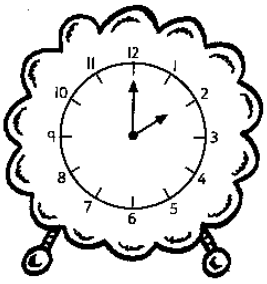

_____

7.

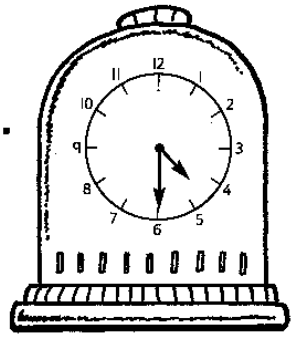

_____

☐/2

8. Write these times in order, from earliest to latest.

half past seven | seven o'clock | six o'clock | half past six

_____ _____ _____ _____

☐/4

Score: ☐/14 Total: ☐

Ferrante